NAME _____ DATE _____

CAMPARING THE NUMBERS

Count the objects and fill in the number bond and place value chart. Complete the sentences to add the tens and ones.

1)

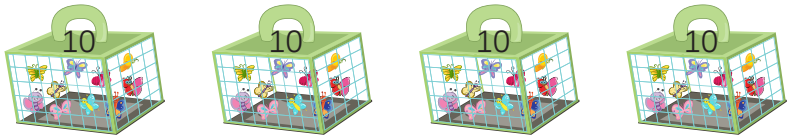

4 x 10 = 40

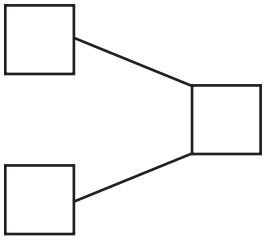

40 + 0 = ____.

How much 40 is more than 40 ? Ans: ____.

2)

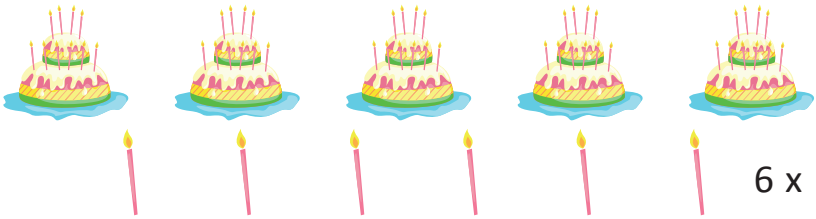

5 x 10 = 50

6 x 1 = 6

Tens	Ones

50 + 6 = ____.

How much 56 is more than 50 ? Ans: ____.

3)

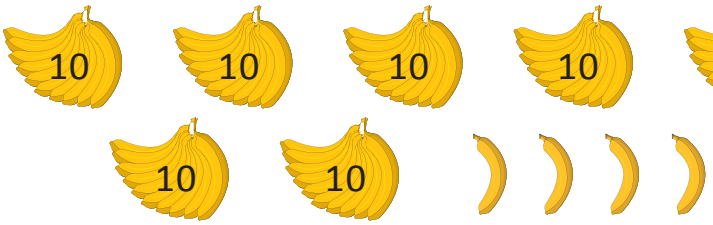

7 x 10 = 70

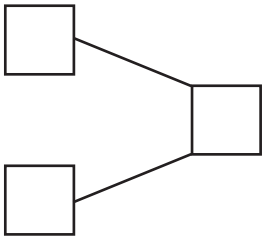

4 x 1 = 4

70 + 4 = ____.

How much 74 is more than 70 ? Ans: ____.

4)

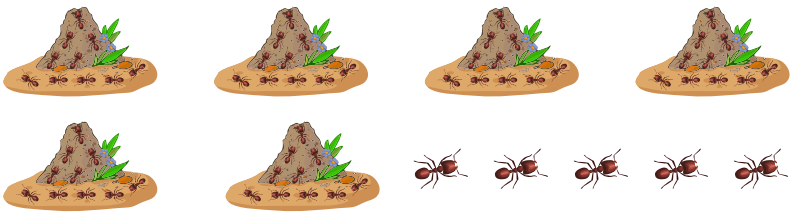

6 x 10 = 60

5 x 1 = 5

Tens	Ones

60 + 5 = ____.

How much 65 is more than 60 ? Ans: ____.

edubuzzkids.com © 2013. All Rights Reserved.